Varied Fluency
Step 1: Compare Mass

National Curriculum Objectives:

Mathematics Year 2: (2M1) Compare and order lengths, mass, volume/capacity and record the results using >, < and =

Differentiation:

Developing Questions to support comparing the mass of two individual objects.
Expected Questions to support comparing the mass of different objects, including multiple sets of each object.
Greater Depth Questions to support comparing the mass of combinations of different objects, including multiple sets of each object.

More Year 2 Mass, Capacity and Temperature resources.

Did you like this resource? Don't forget to review it on our website.

© Classroom Secrets Limited 2019

Compare Mass

1a.

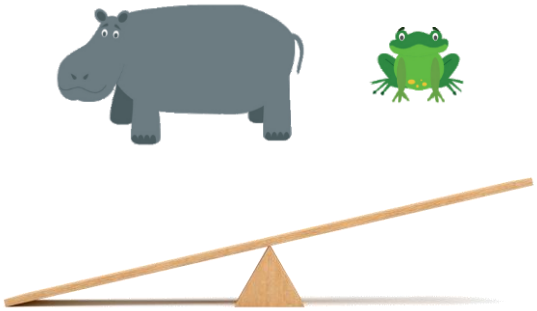

Draw lines to show which side of the balance the objects belong.

VF

Compare Mass

1b.

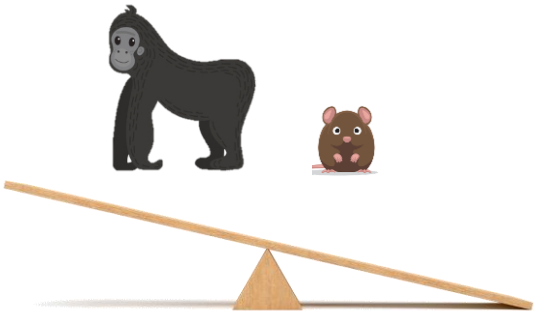

Draw lines to show which side of the balance the objects belong.

VF

2a. Use the words 'more' or 'less' to complete the sentence.

A car weighs _____ than a bike.

VF

2b. Use the words 'more' or 'less' to complete the sentence.

A balloon weighs _____ than a rugby ball.

VF

3a.

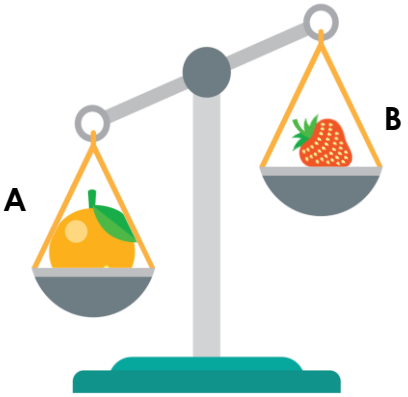

Which is lighter? Which is heavier?

VF

3b.

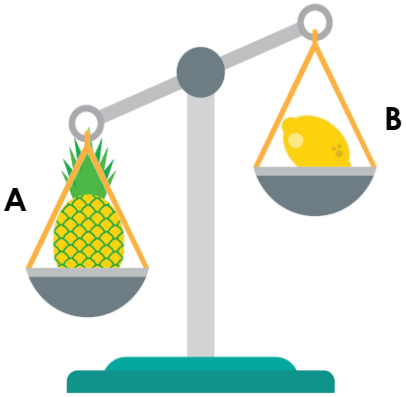

Which is lighter? Which is heavier?

VF

4a. When comparing mass, which symbol could you swap for the underlined words?

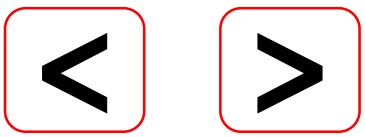

A tree <u>is heavier than</u> a flower.

VF

4b. When comparing mass, which symbol could you swap for the underlined words?

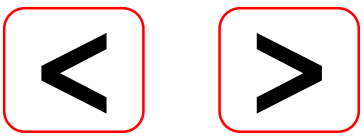

A pencil <u>is lighter than</u> a glue stick.

VF

© Classroom Secrets Limited 2019

Compare Mass

5a.

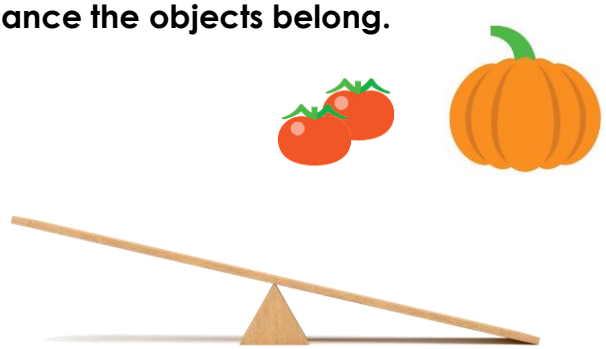

Draw lines to show which side of the balance the objects belong.

VF

Compare Mass

5b.

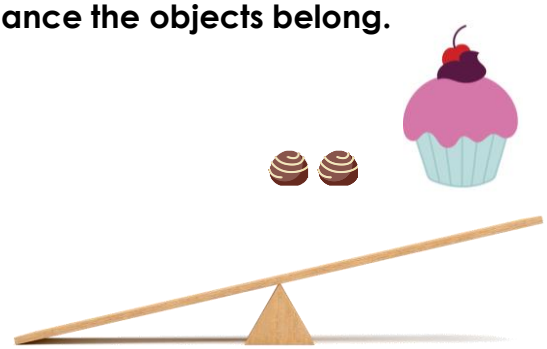

Draw lines to show which side of the balance the objects belong.

VF

6a. Use the words 'more' or 'less' to complete the sentence.

A pair of shoes weighs _____ than a pair of socks.

VF

6b. Use the words 'more' or 'less' to complete the sentence.

Two empty cups weigh _____ than two full cups.

VF

7a.

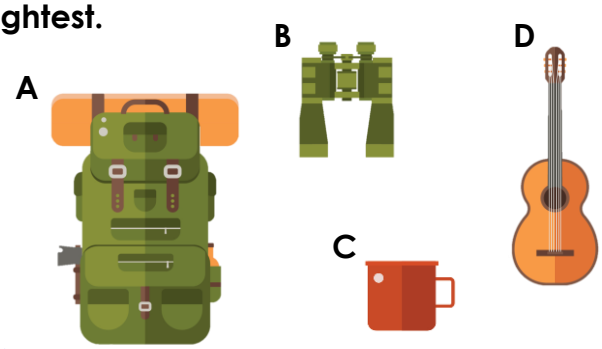

Order these objects from heaviest to lightest.

VF

7b.

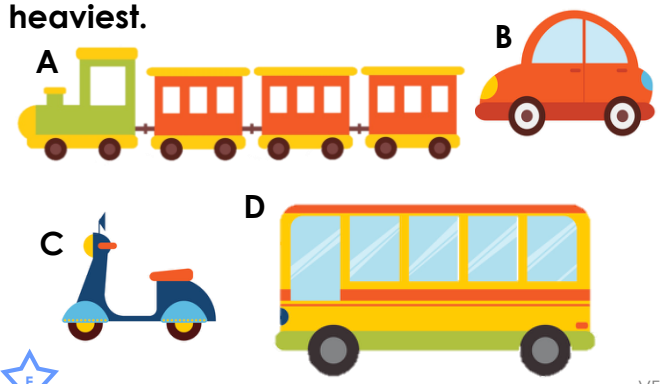

Order these objects from lightest to heaviest.

VF

8a.

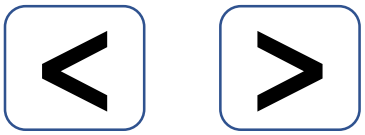

When comparing mass, which symbol could you swap for the underlined words?

A phone <u>is lighter than</u> a laptop.

Sunglasses <u>are heavier than</u> a hat.

VF

8b.

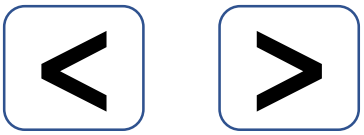

When comparing mass, which symbol could you swap for the underlined words?

A book <u>is heavier than</u> a teddy.

A chair <u>is lighter than</u> a table.

VF

© Classroom Secrets Limited 2019

Compare Mass

9a.

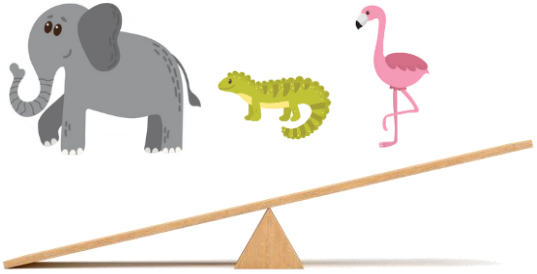

Draw lines from the objects to show which side of the balance they belong. (You can use some or all the objects)

GD VF

Compare Mass

9b.

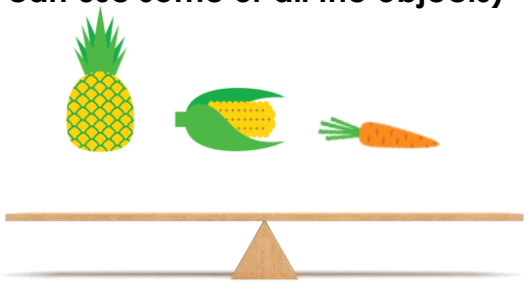

Draw lines from the objects to show which side of the balance they belong. (You can use some or all the objects)

GD VF

10a. Use the words 'more' or 'less' to complete the sentence.

A T-shirt and a pair of socks weigh _____ than a coat.

GD VF

10b. Use the words 'more' or 'less' to complete the sentence.

A pair of earrings and a ring weigh _____ than a watch.

GD VF

11a.

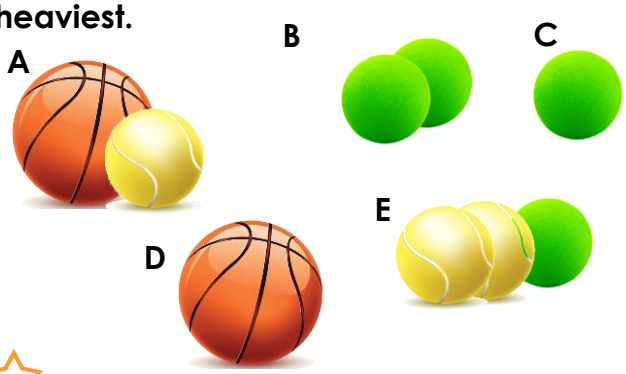

Order these objects from lightest to heaviest.

GD VF

11b.

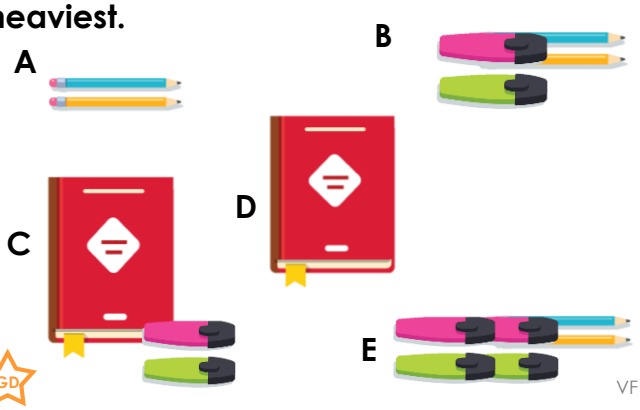

Order these objects from lightest to heaviest.

GD VF

12a.

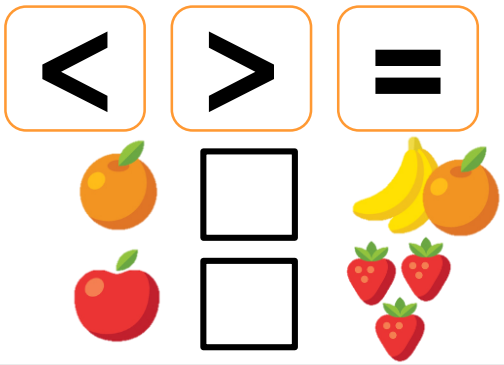

Which symbol could you use to fill in the gap?

GD VF

12b.

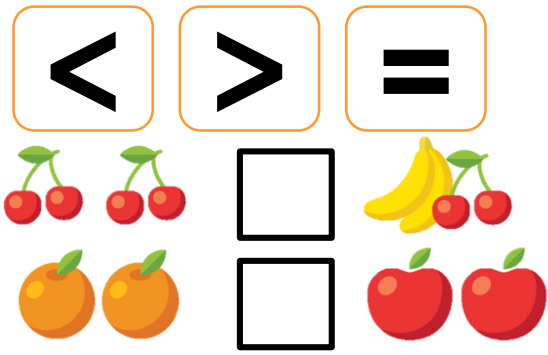

Which symbol could you use to fill in the gap?

GD VF

© Classroom Secrets Limited 2019

Varied Fluency
Compare Mass

Developing

1a. Hippo on the left and frog on the right.
2a. More
3a. The strawberry (B) is lighter. The orange (A) is heavier.
4a. >

Expected

5a. Tomatoes on the left and pumpkin on the right.
6a. More
7a. Rucksack (A) , Guitar (D), Binoculars (B), Cup (C)
8a. <, >

Greater Depth

9a. Answers may vary but could include: elephant on the left with lizard and flamingo on the right.
10a. Less
11a. sponge ball (C), 2 sponge balls (B), 2 tennis balls and a sponge ball (E), basketball (D), basketball and tennis ball (A)
12a. <, >

Varied Fluency
Compare Mass

Developing

1b. Mouse on the left and gorilla on the right.
2b. Less
3b. The lemon (B) is lighter. The pineapple (A) is heavier.
4b. <

Expected

5b. Cupcake on the left and chocolates on the right.
6b. Less
7b. Moped (C), Car (B), Bus (D), Train (A)
8b. >, <

Greater Depth

9b. Answers may vary but could include: pineapple on the left with sweetcorn and carrot on the right.
10b. Less
11b. 2 pencils (A), 2 pencils and 2 highlighters (B), 2 pencils and 4 highlighters (E), a book (D), a book and 2 highlighters (C)
12b. <, =

© Classroom Secrets Limited 2019