CLASSROOM Secrets

#LIFEworkbalance

We have started a #LIFEworkbalance campaign and we need your help to complete our LIFE/work balance survey.

We hope to publish the results soon, so please give 15 minutes of your time to help us get a true picture of school life.

Want to be a part of this campaign? Take the survey on our website and share it with your colleagues!

CLASSROOM Secrets
© Classroom Secrets Limited 2018

Year 1 – Summer Block 6 – Time – Time to the Hour

About This Resource:

This PowerPoint has been designed to support your teaching of this small step. It includes a starter activity and an example of each question from the Varied Fluency and Reasoning and Problem Solving resources also provided in this pack. You can choose to work through all examples provided or a selection of them depending on the needs of your class.

National Curriculum Objectives:

Mathematics Year 1: (1M4a) Tell the time to the hour and half past the hour and draw the hands on a clock face to show these times

More Year 1 Time resources.

Did you like this resource? Don't forget to review it on our website.

CLASSROOM Secrets
© Classroom Secrets Limited 2018

Step 3: Time to the Hour

© Classroom Secrets Limited 2018

Introduction

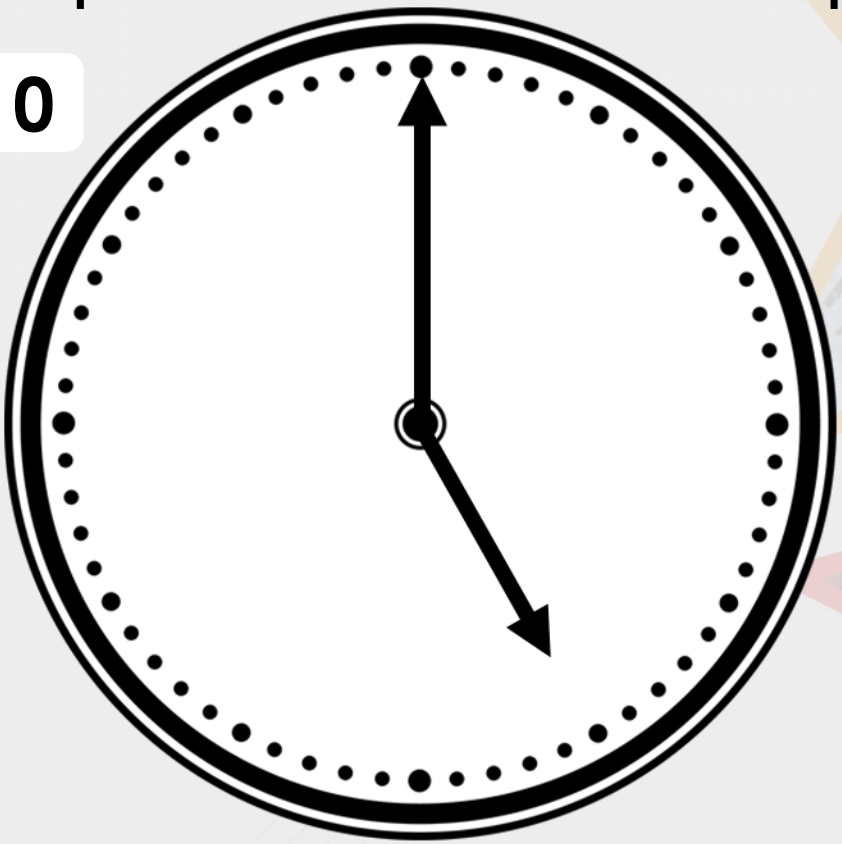

The numbers have fallen off the clock face.
Can you put them back in the correct place?

5 10 11 6 8 4 1 9 12 2 3 7

What time is it? How do you know?

CLASSROOM Secrets
© Classroom Secrets Limited 2018

Introduction

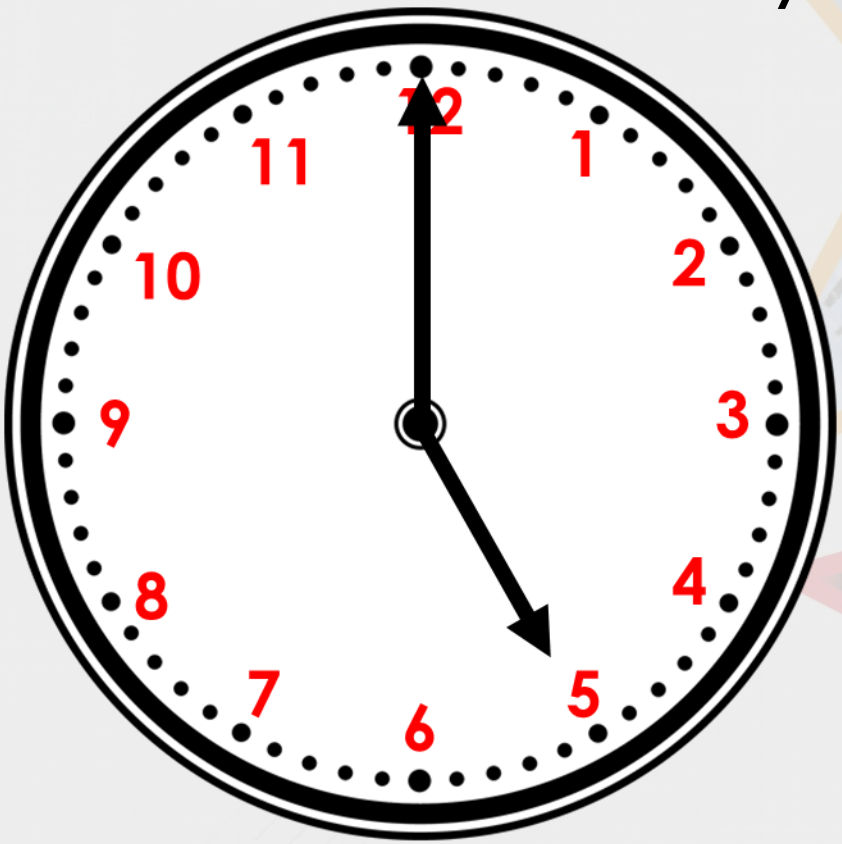

The numbers have fallen off the clock face.
Position the numbers correctly.

What time is it? How do you know?

It is 5 o'clock.

The minute hand is pointing to 12 and the hour hand is pointing to 5.

CLASSROOM Secrets
© Classroom Secrets Limited 2018

Varied Fluency 1

Which clock shows 7 o'clock?

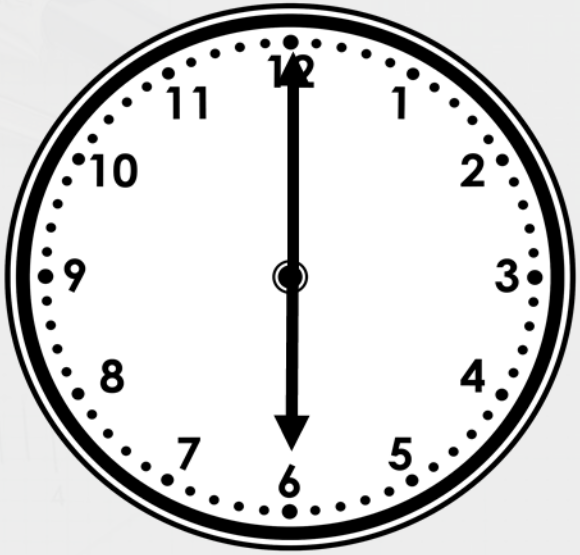

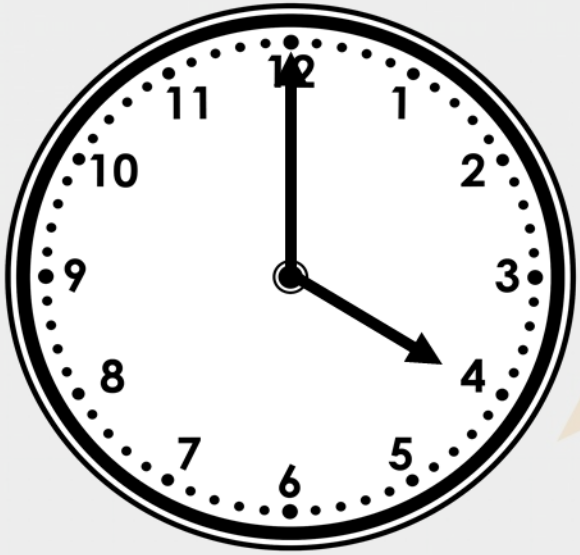

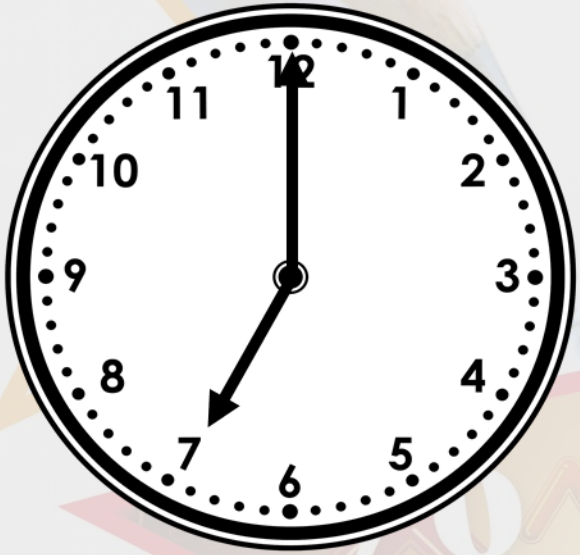

Clock A

Clock B

Clock C

© Classroom Secrets Limited 2018

Varied Fluency 1

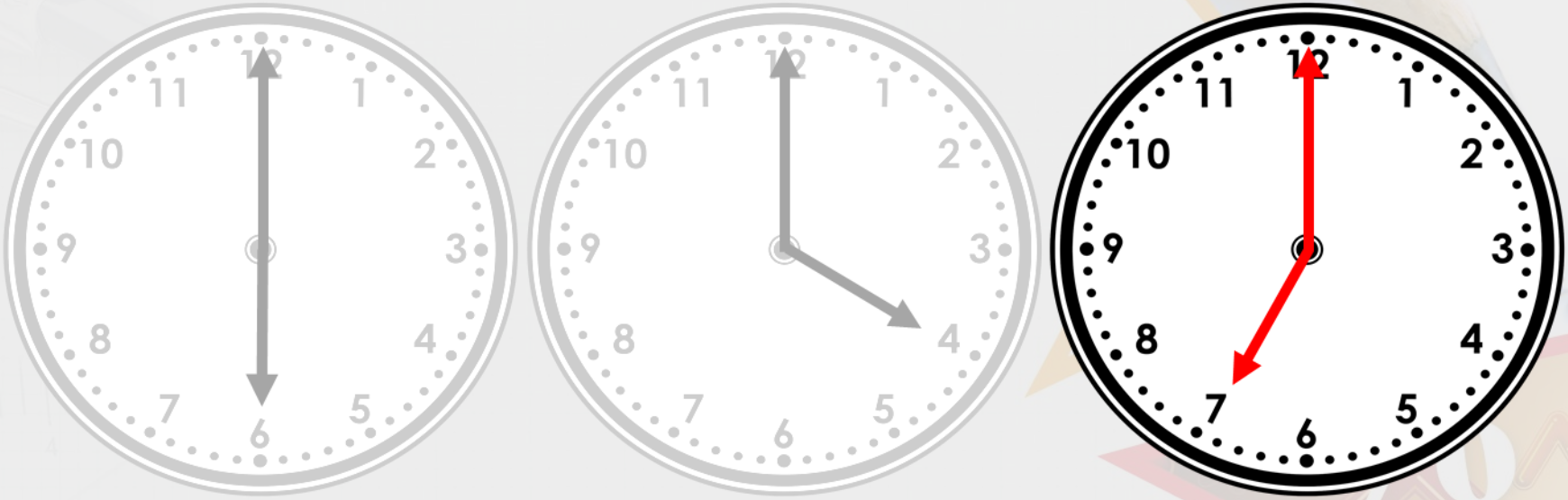

Which clock shows 7 o'clock?

Clock A

Clock B

Clock C

© Classroom Secrets Limited 2018

Varied Fluency 2

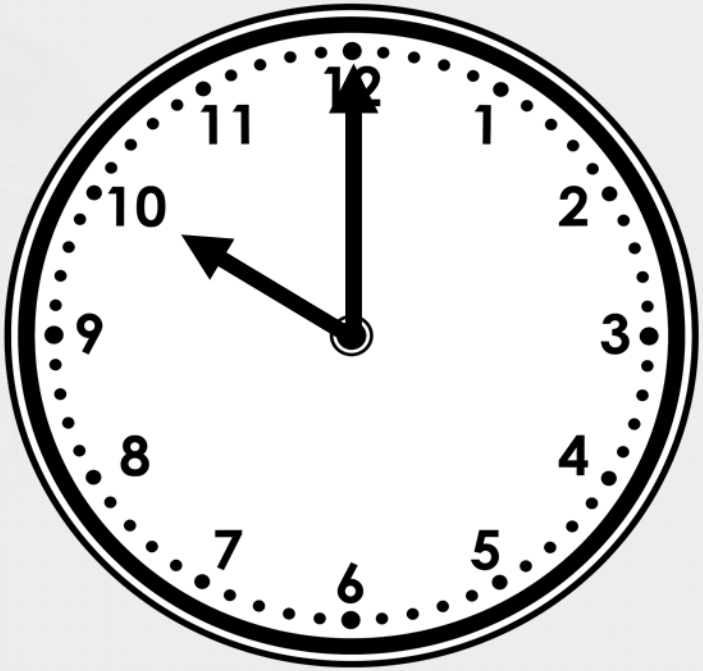

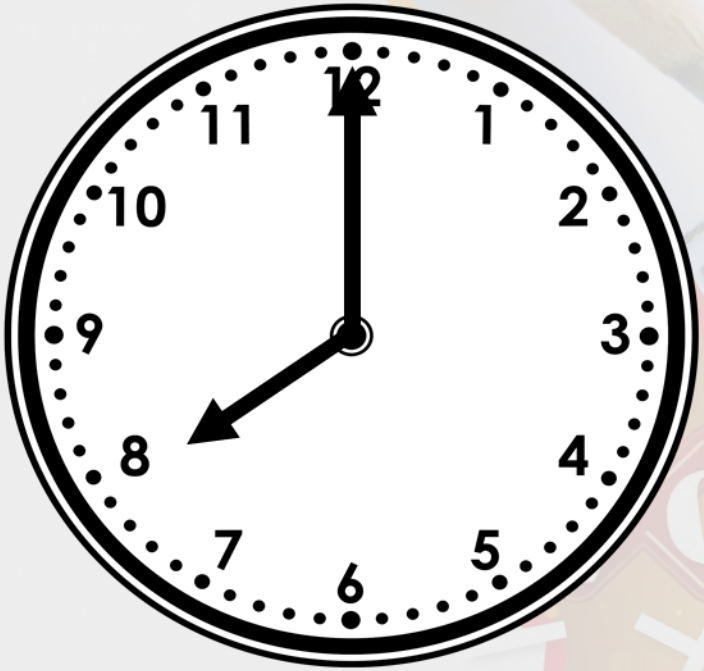

Write the time shown on each clock in words.

© Classroom Secrets Limited 2018

Varied Fluency 2

Write the time shown on each clock in words.

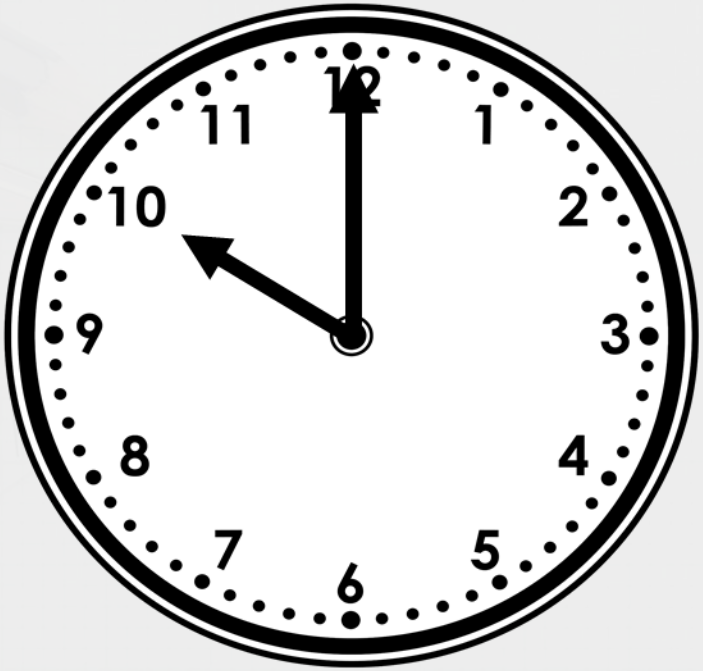

ten o'clock

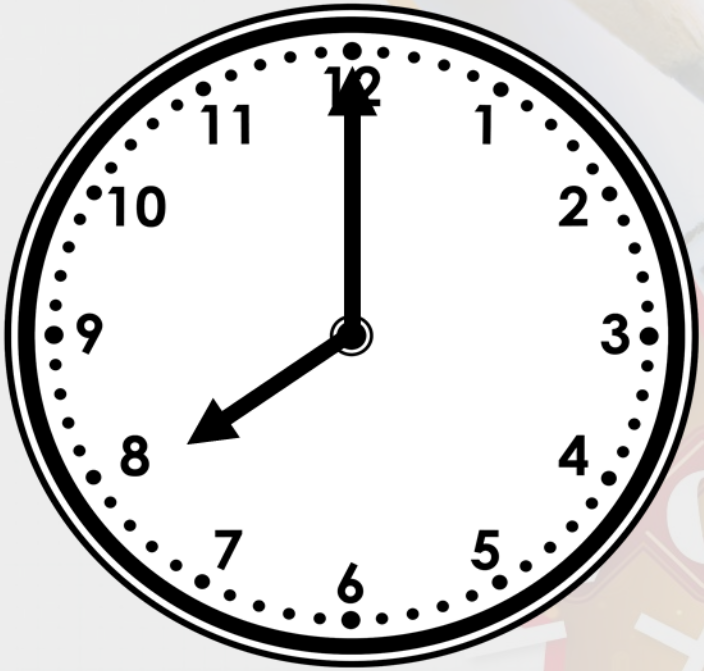

eight o'clock

© Classroom Secrets Limited 2018

Varied Fluency 3

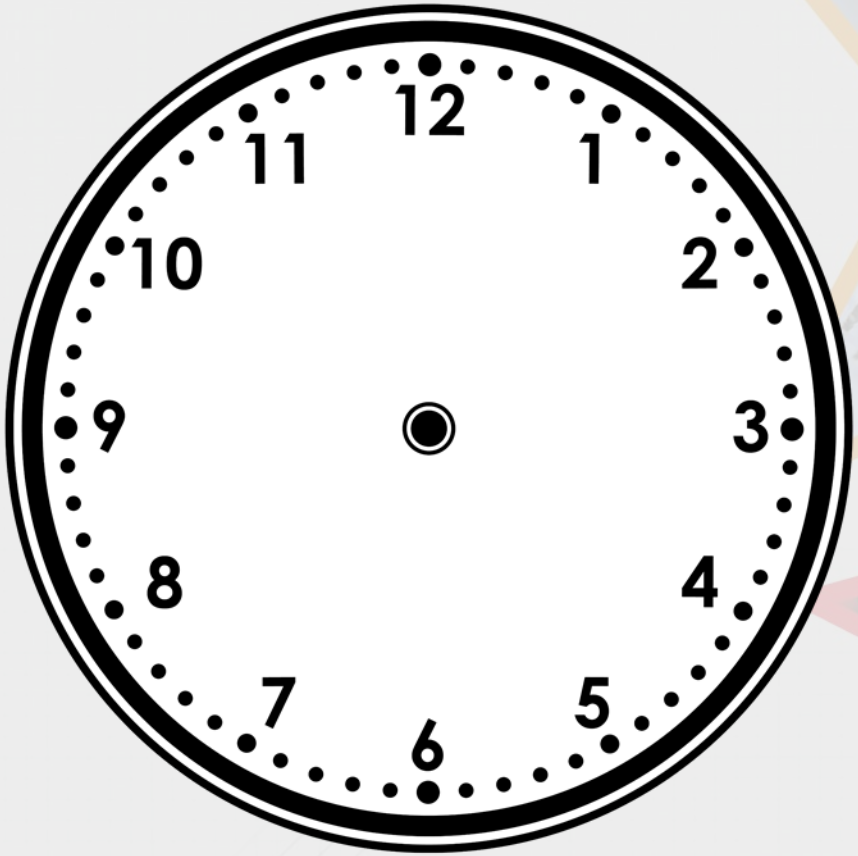

Draw the hands to show eight o'clock.

CLASSROOM Secrets
© Classroom Secrets Limited 2018

Varied Fluency 3

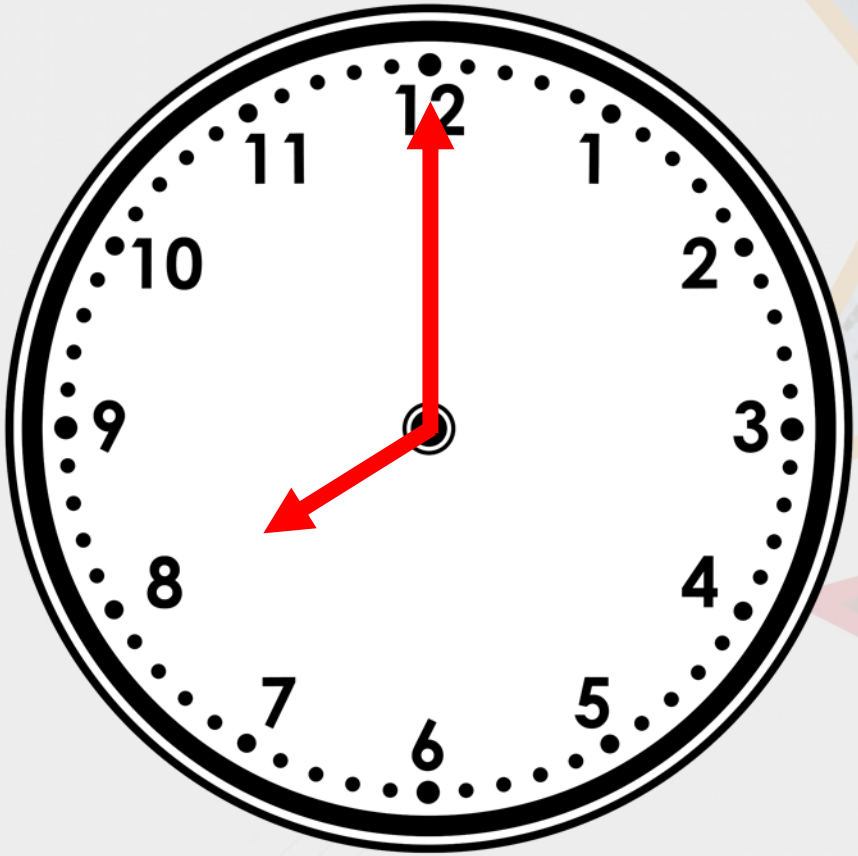

Draw the hands to show eight o'clock.

CLASSROOM Secrets
© Classroom Secrets Limited 2018

Varied Fluency 4

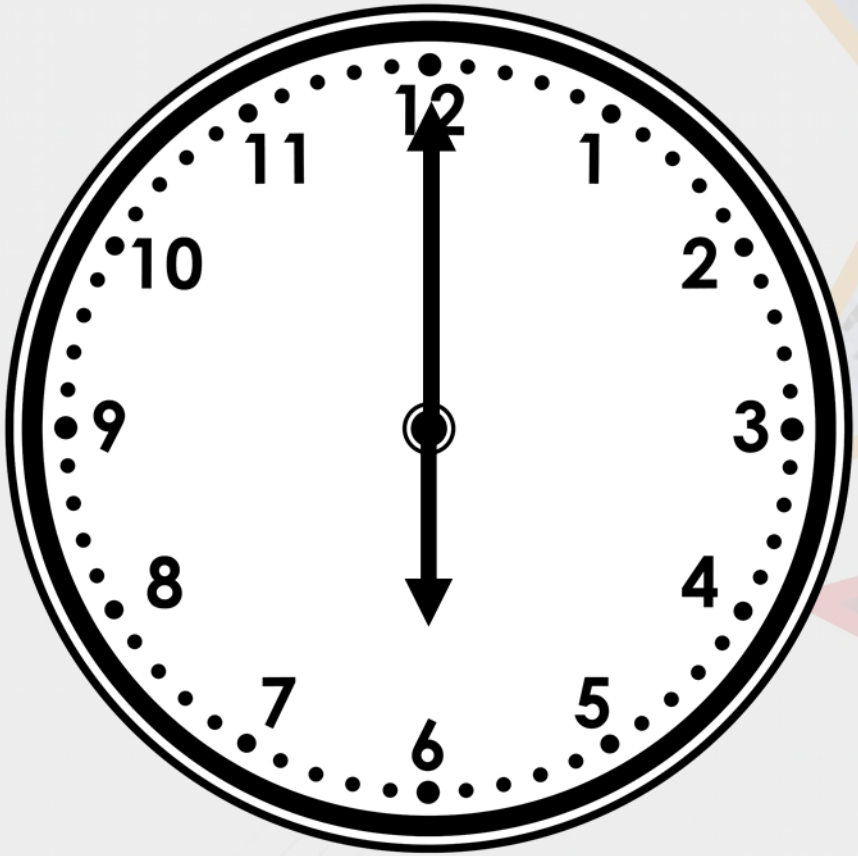

True or false? The time is six o'clock.

© Classroom Secrets Limited 2018

Varied Fluency 4

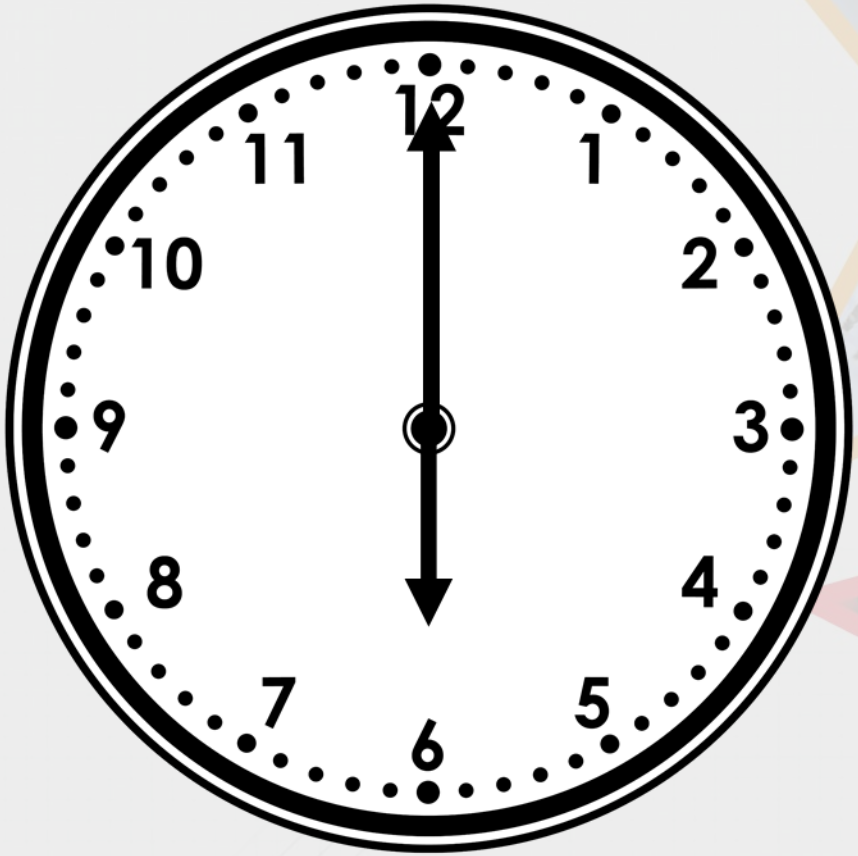

True or false? The time is six o'clock.

True

© Classroom Secrets Limited 2018

Reasoning 1

Two children show nine o'clock on a clock.

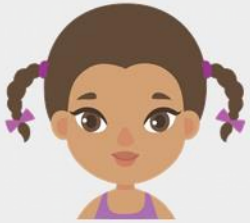

Chloe

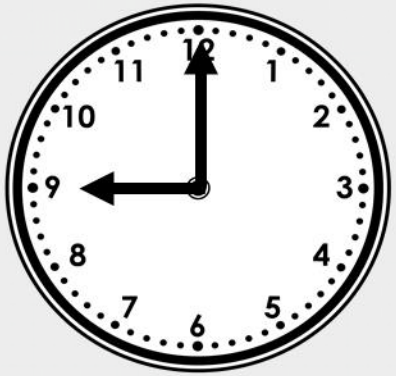

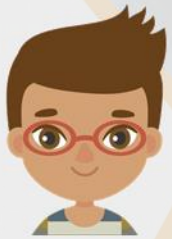

Ryan

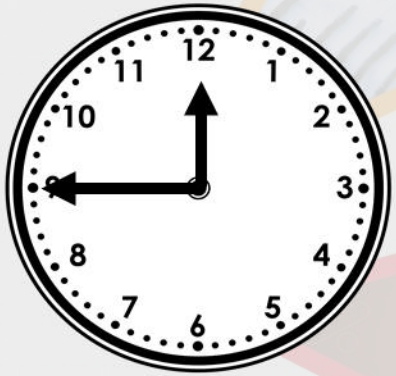

Who is correct? Explain how you know.

© Classroom Secrets Limited 2018

Reasoning 1

Two children show nine o'clock on a clock.

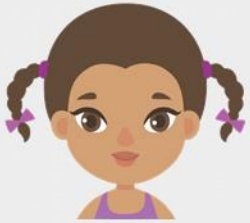

Chloe

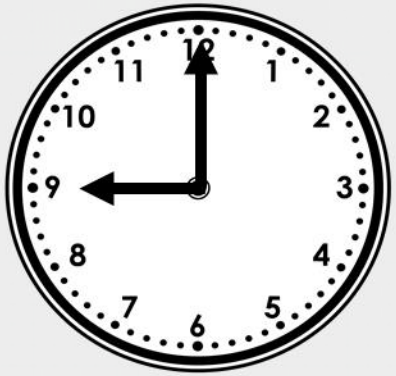

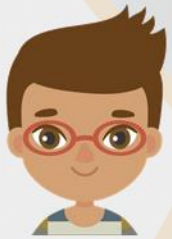

Ryan

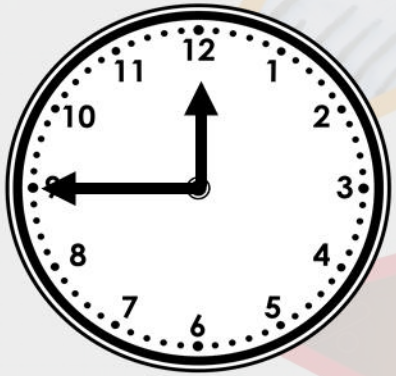

Who is correct? Explain how you know.

Chloe is correct because…

© Classroom Secrets Limited 2018

Reasoning 1

Two children show nine o'clock on a clock.

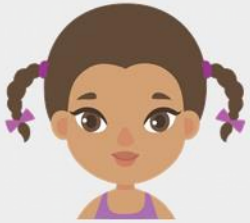

Chloe

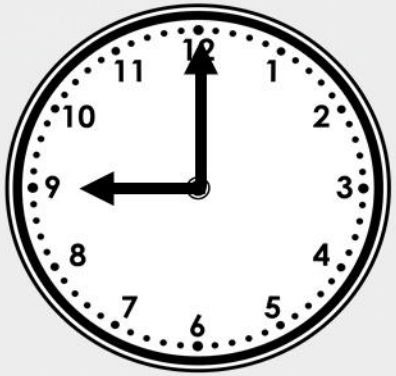

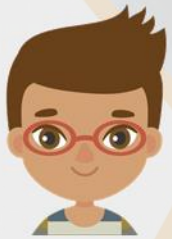

Ryan

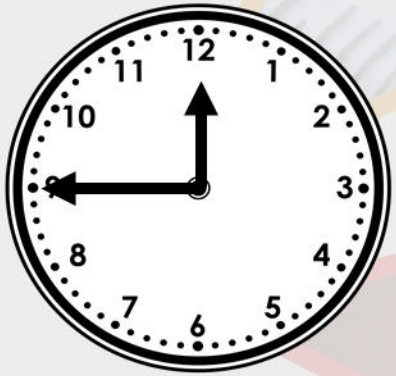

Who is correct? Explain how you know.

Chloe is correct because the hour hand is pointing to 9 and the minute hand is pointing to 12. Ryan is incorrect because the hands are the wrong way round.

CLASSROOM Secrets
© Classroom Secrets Limited 2018

Problem Solving 1

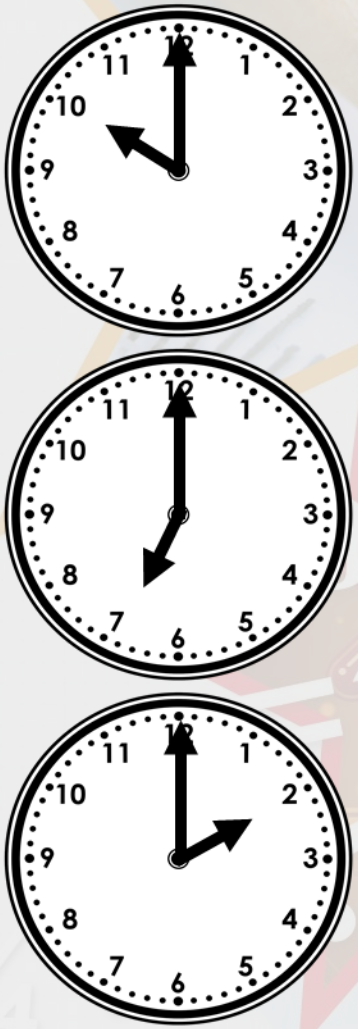

Match two pairs to find the odd one out.

two o’clock

ten o’clock

© Classroom Secrets Limited 2018

Problem Solving 1

Match two pairs to find the odd one out.

two o'clock

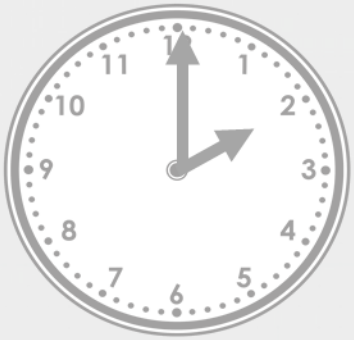

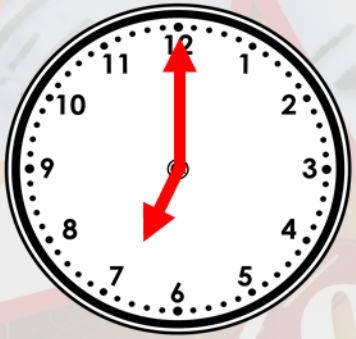

ten o'clock

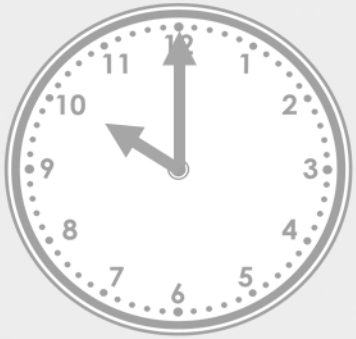

CLASSROOM Secrets
© Classroom Secrets Limited 2018

Problem Solving 2

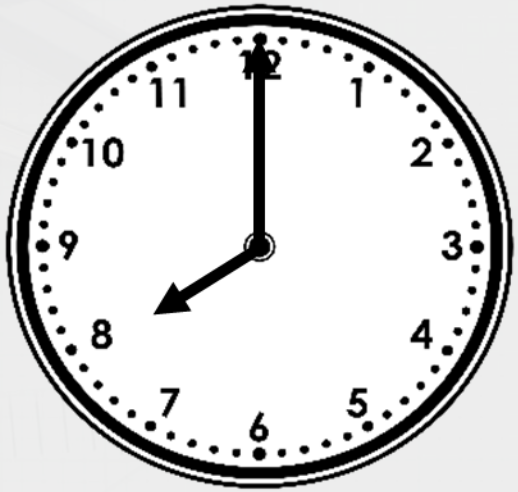

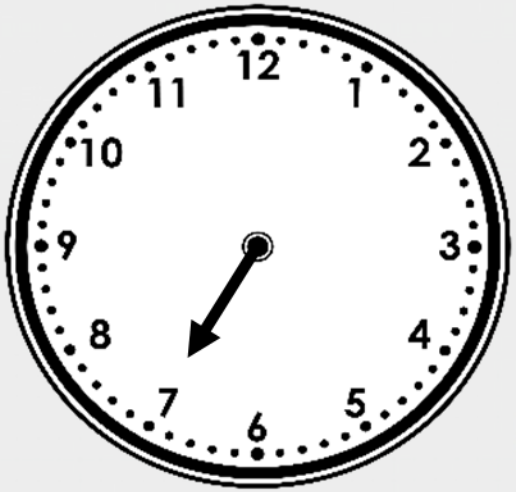

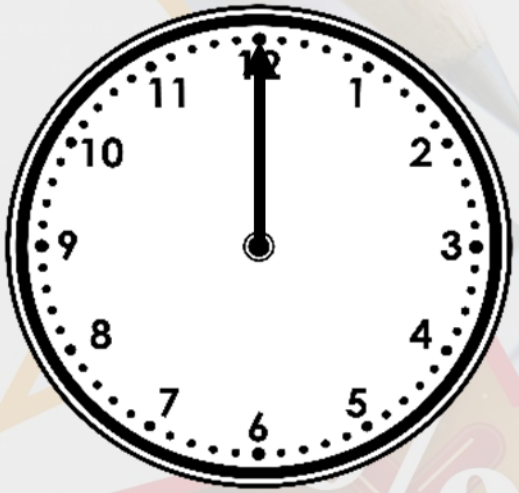

Add the hands to each clock and write the time in words to complete the pattern.

____ o'clock	seven o'clock	6 _____

CLASSROOM Secrets
© Classroom Secrets Limited 2018

Problem Solving 2

Add the hands to each clock and write the time in words to complete the pattern.

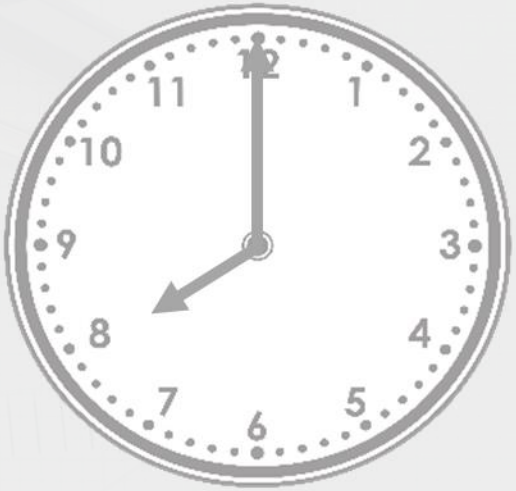

8 o'clock

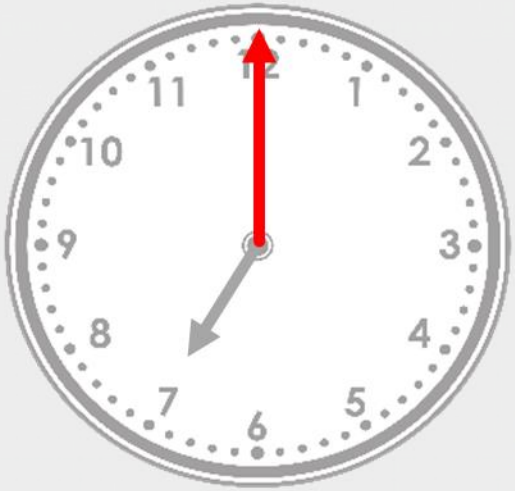

seven o'clock

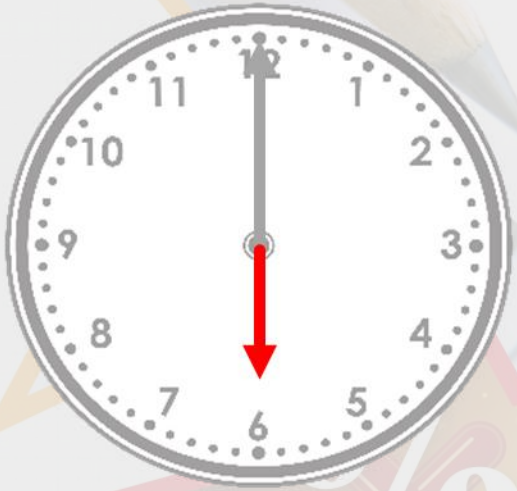

6 o'clock

CLASSROOM Secrets
© Classroom Secrets Limited 2018