Varied Fluency
Step 1: Comparing Time

National Curriculum Objectives:

Mathematics Year 1: (1M1) Compare, describe and solve practical problems for time

Differentiation:

Developing Questions to support comparing two durations of time, using the vocabulary earlier, later, longer, shorter, faster and slower. Clocks used where compared times are either both to the half hour or both to the hour. Units of seconds, minutes and hours compared; numbers in multiples of 10.
Expected Questions to support comparing up to three durations of time, using the vocabulary earlier, later, longer, shorter, faster, slower and ordinal numbers. Clocks used where compared times are shown as to the half hour or to the hour. Units of seconds, minutes and hours compared.
Greater Depth Questions to support comparing up to three durations of time, using the vocabulary earlier, later, earliest, latest, longer, shorter, longest, shortest, faster, fastest, slower, slowest and ordinal numbers. Clocks used with time to the half hour; some digits missing from clocks. Units of seconds, minutes and hours compared where durations are of similar value.

More Year 1 Time resources.

Did you like this resource? Don't forget to review it on our website.

© Classroom Secrets Limited 2018

Comparing Time

1a.

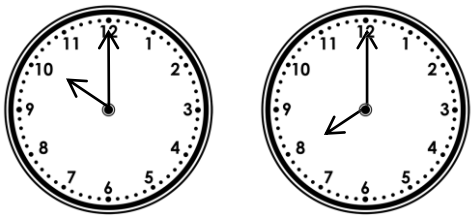

These times are in the morning. Circle the earliest time.

VF

2a. Mikey did 10 push ups faster than Farah. True or false?

Name	Time
Farah	30 seconds
Mikey	20 seconds

VF

3a.

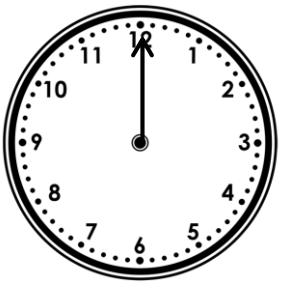

Draw a time that is earlier than five o'clock in the afternoon.

VF

4a. True or false?

10 seconds < 10 minutes

VF

5a. Which is longer:

50 seconds or 30 seconds?

VF

Comparing Time

1b.

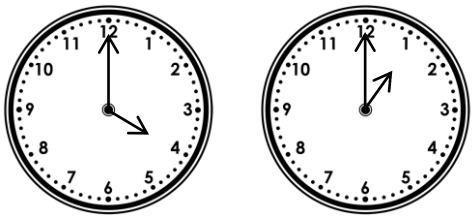

These times are in the afternoon. Circle the latest time.

VF

2b. May ran 5km slower than Habeel. True or false?

Name	Time
Habeel	30 minutes
May	40 minutes

VF

3b.

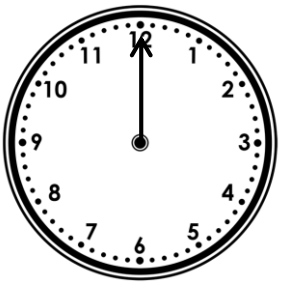

Draw a time that is later than eight o'clock in the morning.

VF

4b. True or false?

30 seconds > 30 minutes

VF

5b. Which is shorter:

10 minutes or 30 minutes?

VF

© Classroom Secrets Limited 2018

Comparing Time

6a.

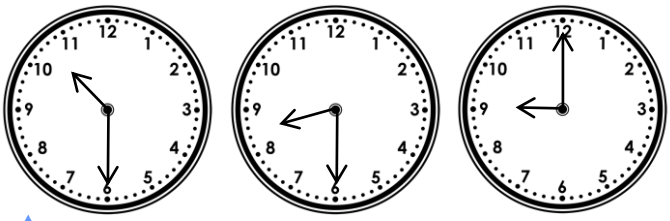

These times are all in the morning. Circle the earliest time.

VF

7a. Sarah did 10 star jumps faster than Jimmy. True or false?

Name	Time
Sarah	34 seconds
Jimmy	37 seconds
Michelle	1 minute

Who came 2nd in the competition?

VF

8a.

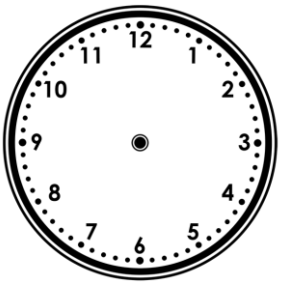

Draw a time that is earlier than half past six in the evening.

VF

9a. True or false?

30 seconds < 1 minute

VF

10a. Which is longer:

4 minutes or 4 seconds?

VF

Comparing Time

6b.

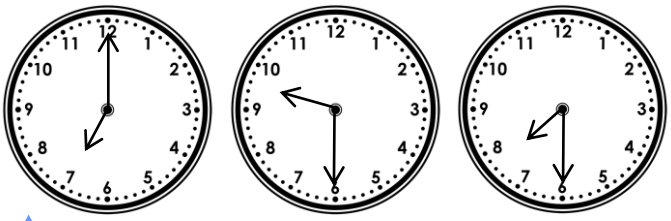

These times are all in the evening. Circle the latest time.

VF

7b. Holly ran around the park slower than Isaac. True or false?

Name	Time
Isaac	11 minutes
Robbie	15 minutes
Holly	10 minutes

Who came 1st in the competition?

VF

8b.

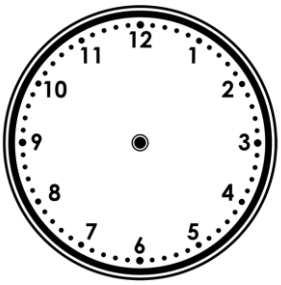

Draw a time that is later than seven o'clock in the morning.

VF

9b. True or false?

17 seconds > 7 hours

VF

10b. Which is shorter:

6 hours or 6 minutes?

VF

© Classroom Secrets Limited 2018

Comparing Time

11a.

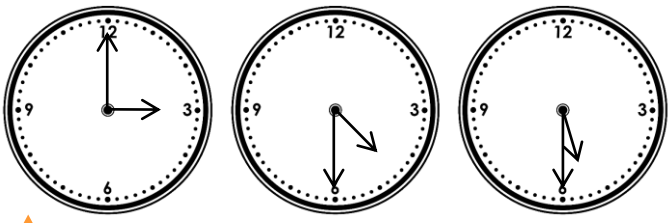

These times are all in the afternoon. Circle the latest time.

GD VF

12a. Hayley did 30 sit-ups faster than Tim. True or false?

Name	Time
Tim	1 minute
Maria	58 seconds
Hayley	67 seconds

Who came 2nd in the competition?

GD VF

13a.

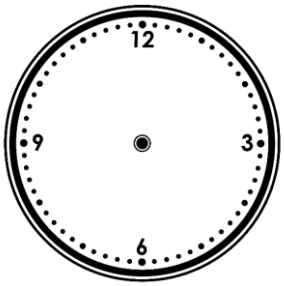

Draw a time that is later than half past two in the afternoon.

GD VF

14a. True or false?

6 seconds < 1 minute

GD VF

15a. Which is the longest:

11 minutes 5 seconds
or
3 hours 3 minutes?

GD VF

Comparing Time

11b.

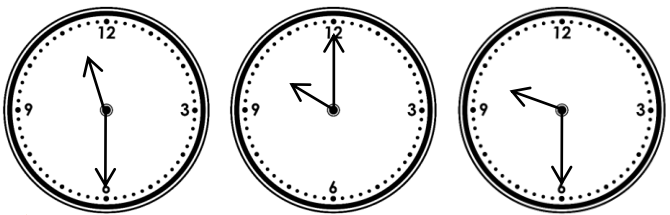

These times are all in the morning. Circle the earliest time.

GD VF

12b. Kadie ran 10km slower than Wayne. True or false?

Name	Time
Wayne	1 hour 5 minutes
Kadie	68 minutes
Judd	1 hour 4 minutes

Who came 1st in the competition?

GD VF

13b.

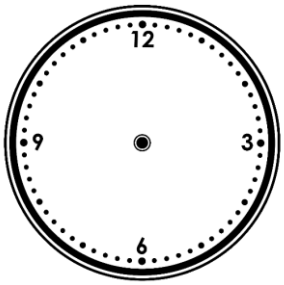

Draw a time that is earlier than four o'clock in the morning.

GD VF

14b. True or false?

65 minutes > 1 minute 8 seconds

GD VF

15b. Which is the shortest:

75 seconds
or
1 minute 30 seconds?

GD VF

© Classroom Secrets Limited 2018

Varied Fluency
Comparing Time

Developing
1a. 8:00
2a. True
3a. Small hand drawn to 12, 1, 2, 3 or 4.
4a. True
5a. 50 seconds

Expected
6a. 8:30
7a. True; Jimmy came second.
8a. Any time between 12 and 6:29
9a. True
10a. 4 minutes

Greater Depth
11a. 5:30
12a. False. Tim came second.
13a. Any time between 2:31 and 11:59
14a. False
15a. 3 hours 3 minutes

Varied Fluency
Comparing Time

Developing
1b. 4:00
2b. True
3b. Small hand drawn to 9, 10 or 11.
4b. False
5b. 10 minutes

Expected
6b. 9:30
7b. False; Holly came first.
8b. Any time between 7:01 and 11:59
9b. False
10b. 6 minutes

Greater Depth
11b. 9:30
12b. True. Judd came first.
13b. Any time between 12 and 3:59
14b. False
15b. 75 seconds

© Classroom Secrets Limited 2019