Maths

To compare different amounts of money

Independent task

Mrs Bramble & Miss Sidhu

Independent Task 1

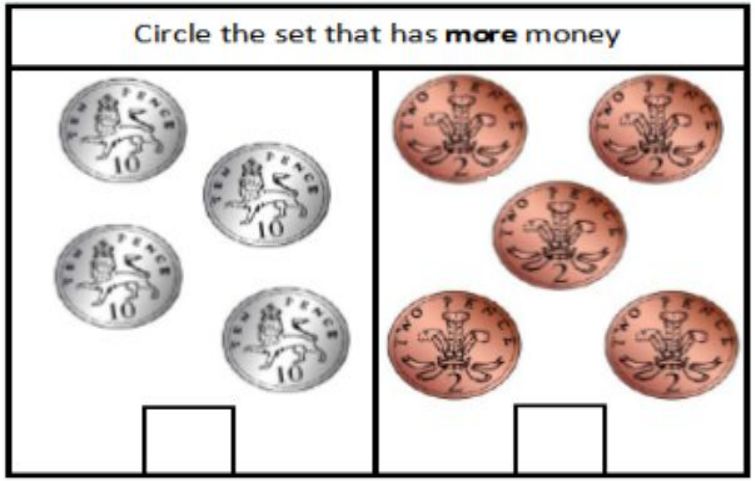

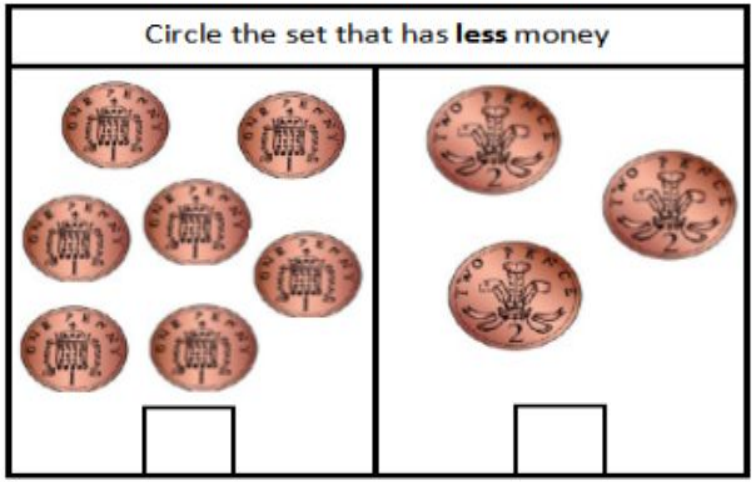

Independent Task 2

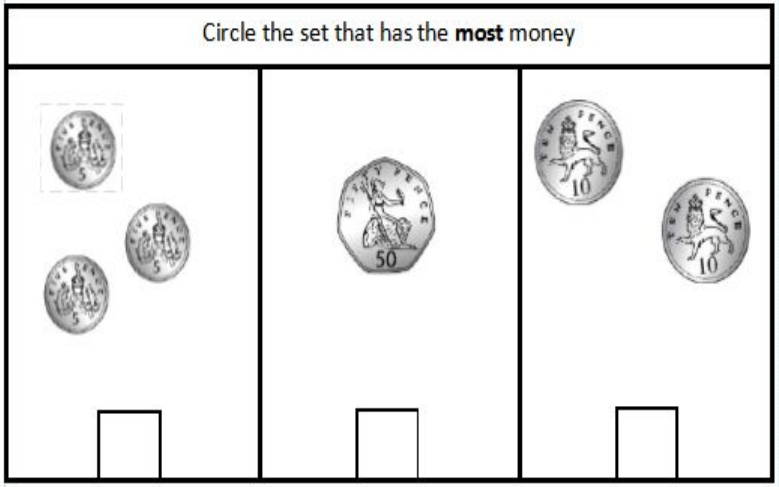

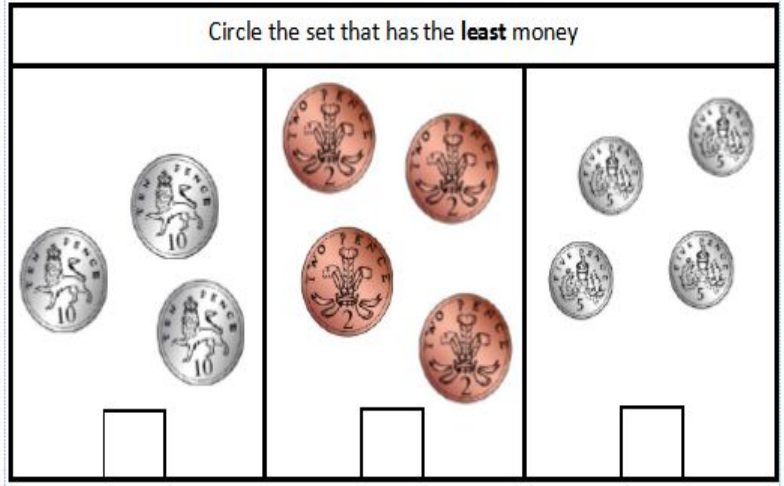

Answers

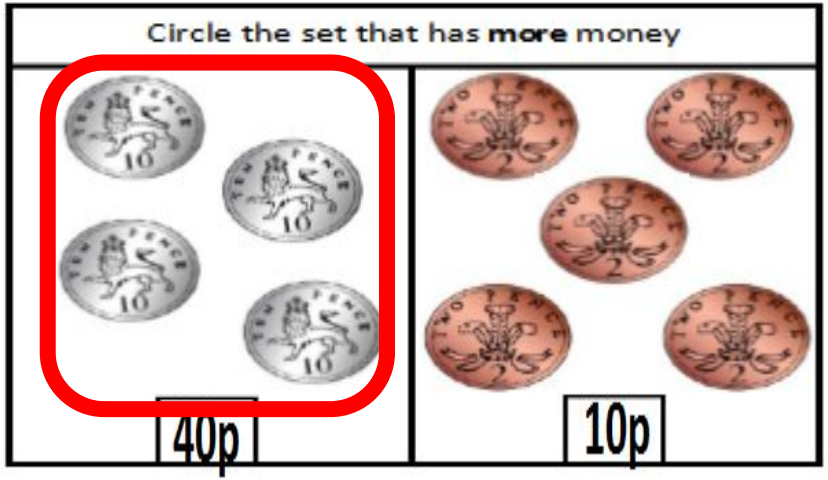

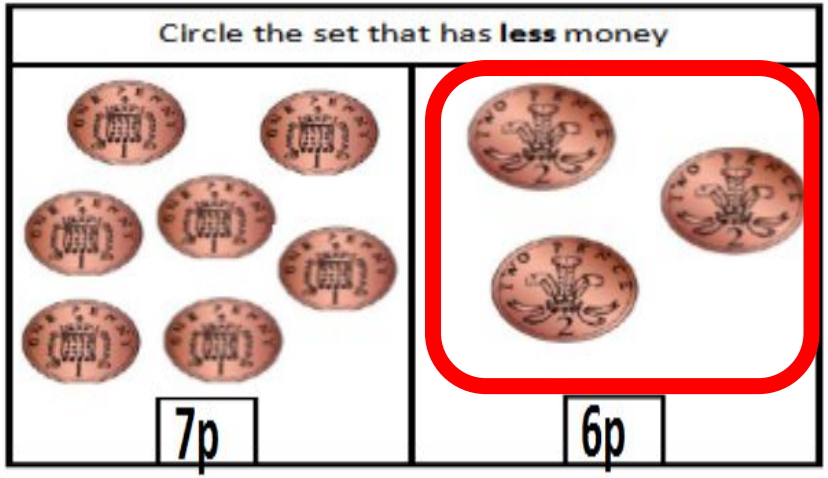

Circle the set that has **more** money
40p
10p

Circle the set that has **less** money
7p
6p

Answers

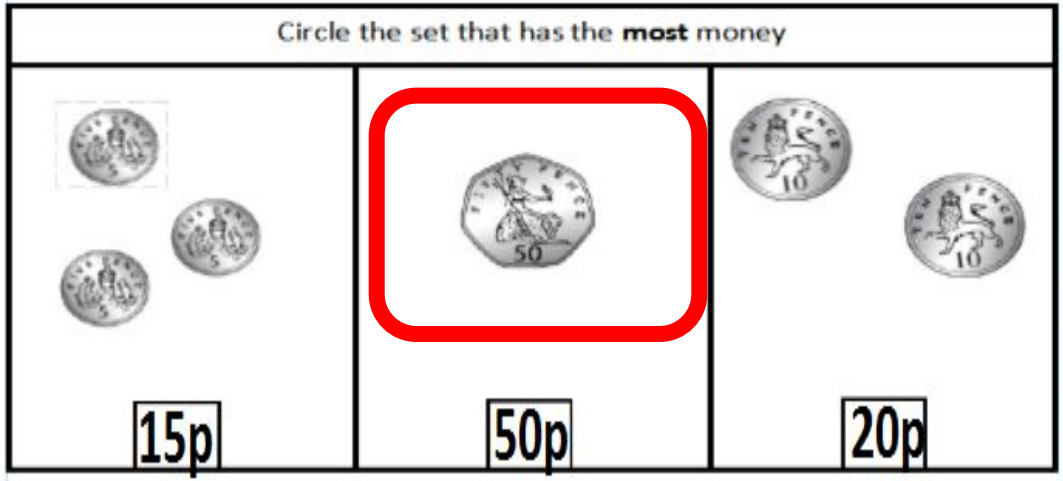

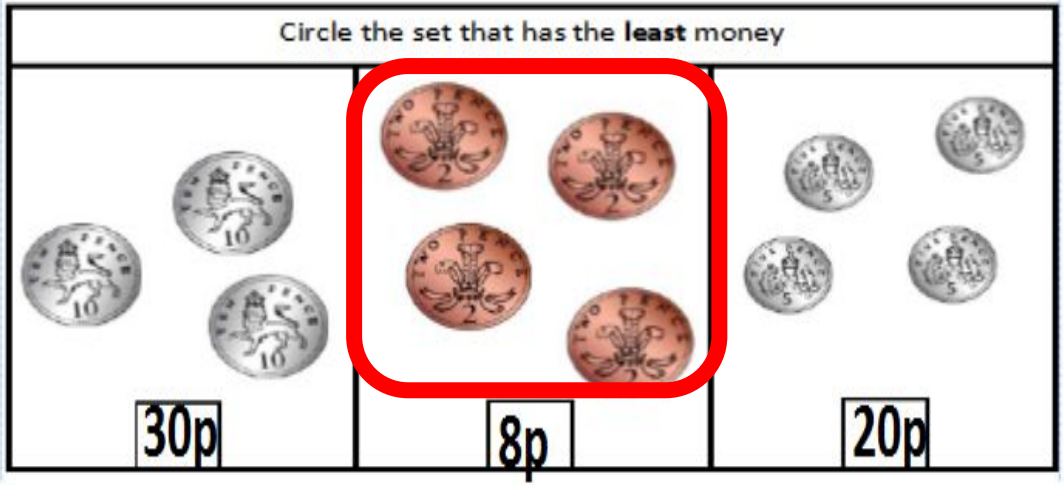

Circle the set that has the **most** money
15p
50p
20p

Circle the set that has the **least** money
30p
8p
20p