Divide by 8

1 Complete the sentences.

a)

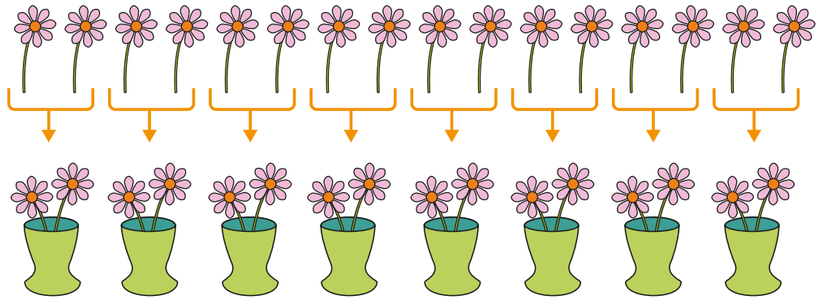

There are ☐ flowers.

There are ☐ vases.

Each vase has ☐ flowers.

16 shared into ☐ equal groups is ☐

b)

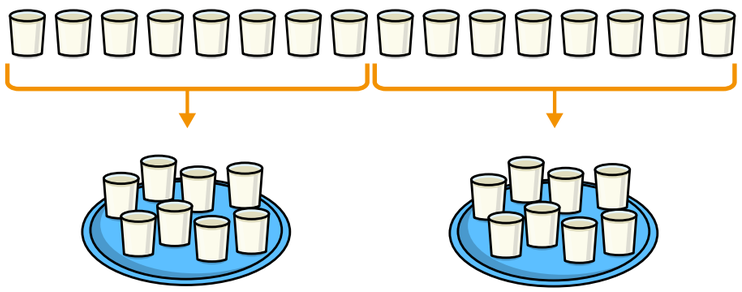

There are 16 glasses of milk.

There are ☐ glasses of milk on each tray.

There are ☐ trays.

16 shared into ☐ equal groups is ☐

2 Use the arrays to help you complete the divisions.

Draw on the arrays to show your workings.

a)

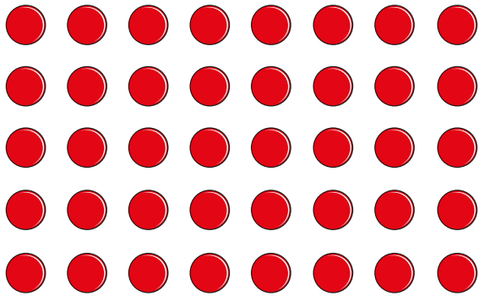

40 ÷ 8 = ☐

b)

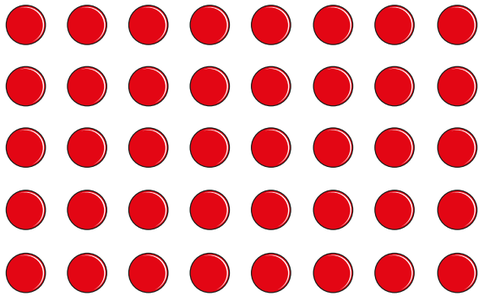

40 ÷ 5 = ☐

3

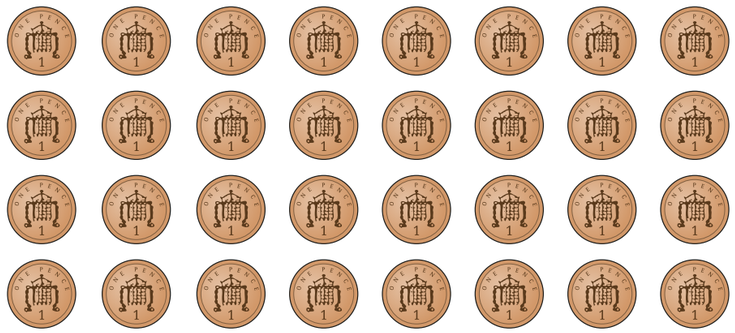

32 coins are shared between 8 people.

How many coins does each person get?

Complete the division.

☐ ÷ ☐ = ☐

© White Rose Maths 2019

4 Complete the bar models and division statements.

a)

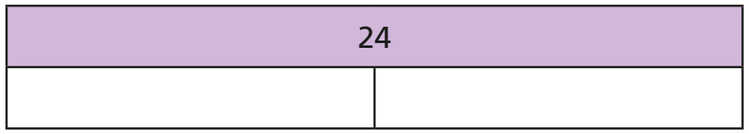

☐ ÷ ☐ = ☐

b)

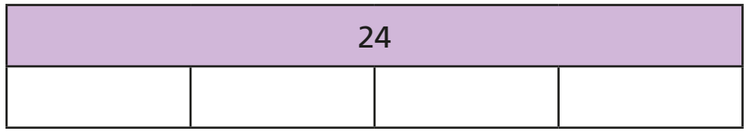

☐ ÷ ☐ = ☐

c)

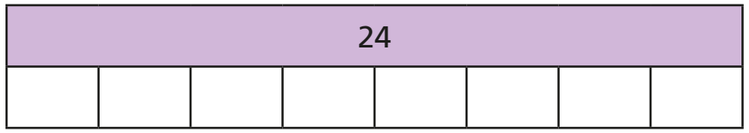

☐ ÷ ☐ = ☐

What do you notice?

5 40 kg of potatoes are packed into 8 kg bags.

How many 8 kg bags can be filled?

☐

6 **a)** Match the number story to the bar model.

56 sweets are shared equally between 8 party bags.

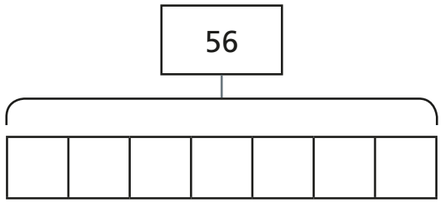

56 sweets are put into party bags. There are 8 sweets in each bag.

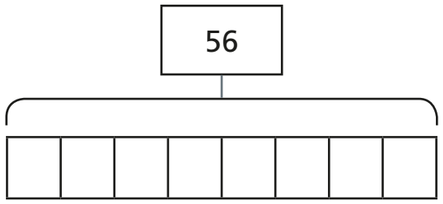

b) Complete the bar models.

c)

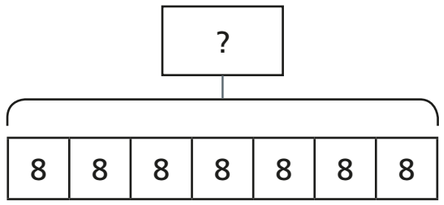

Think of a number story to match this bar model.

7 Circle the numbers that divide by 8 exactly.

23 **28** **32** **64** **65**

How did you work this out?

© White Rose Maths 2019