Maths

To solve problems using repeated patterns

Miss Sidhu

Independent Task 1

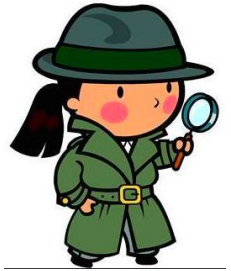

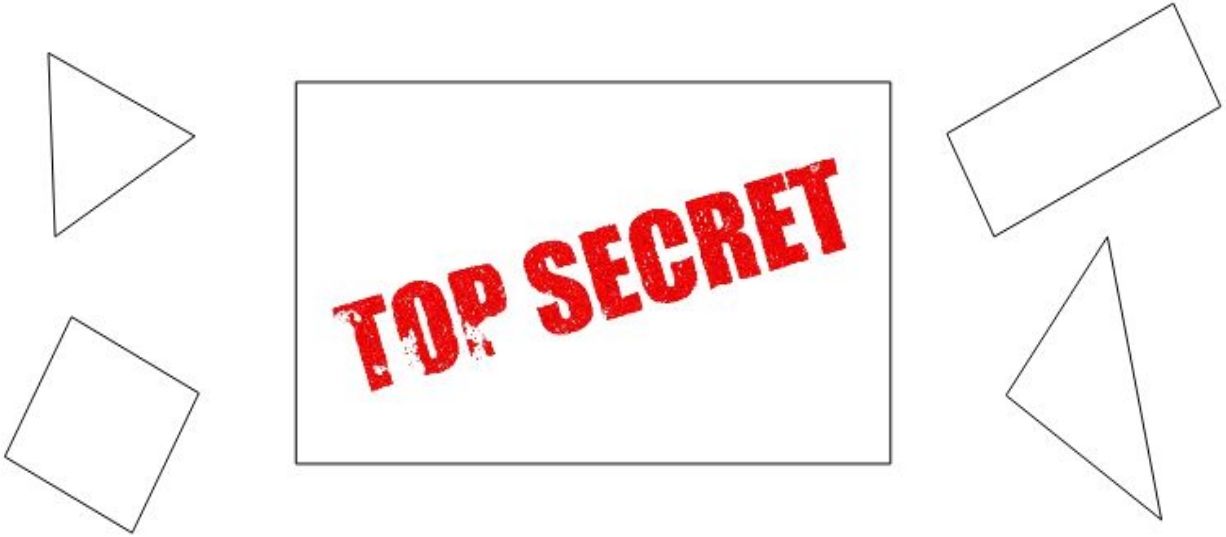

Clue: the shapes have 24 sides in total. All the shapes are the same.

How many triangles have 24 sides?

How many squares have 24 sides?

How many rectangles have 24 sides?

Code Two (24)

Independent Task 1 Answers

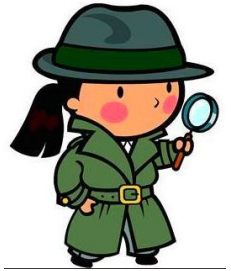

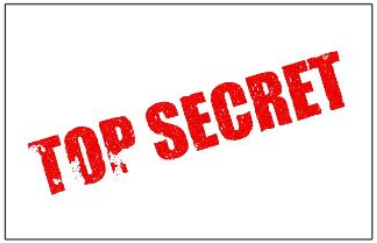

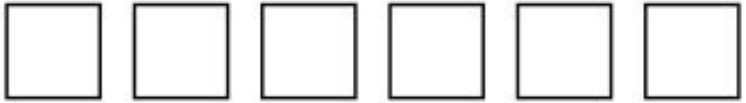

or

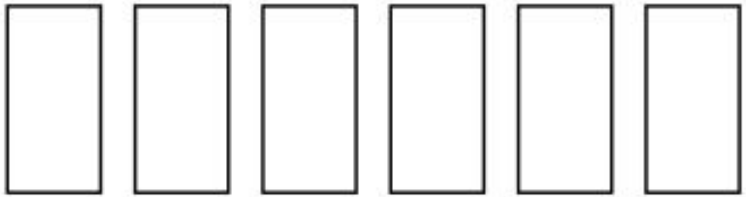

or

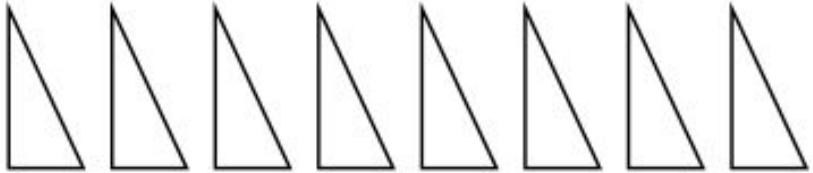

Code Two
(24)

Challenge

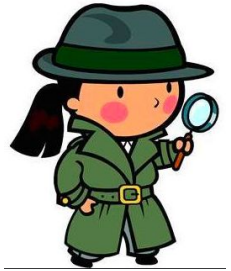

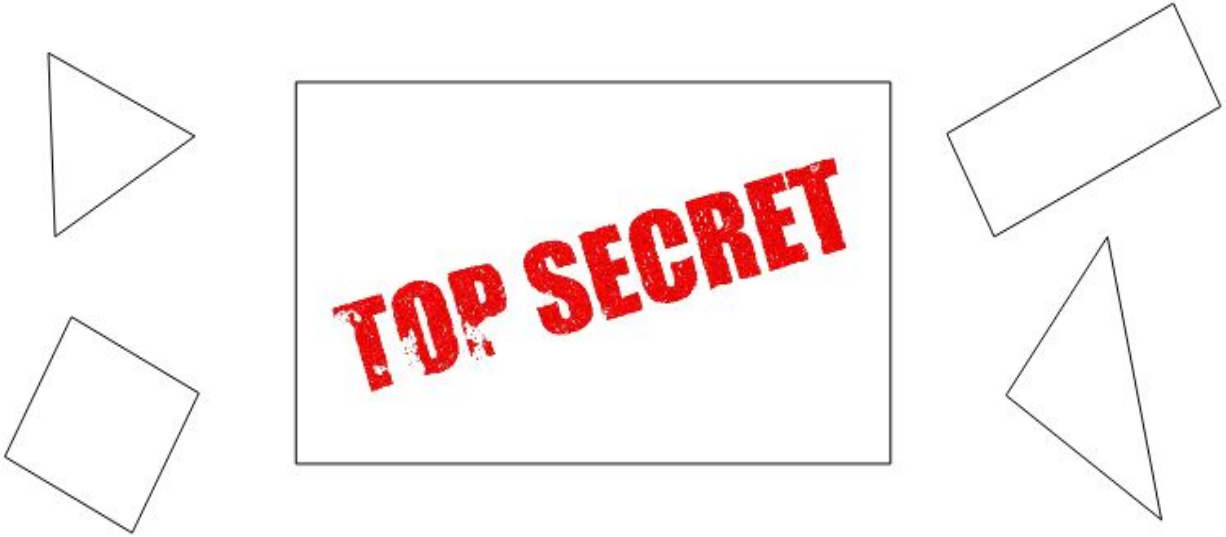

Code Three (15)

Clue: the shapes have 15 sides in total. All the shapes are the same.

Challenge answers

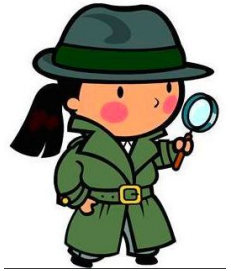

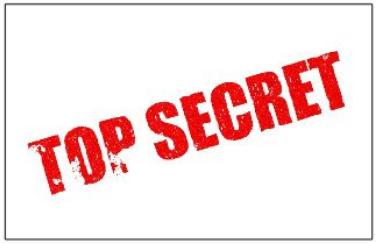

Code Three
(15)

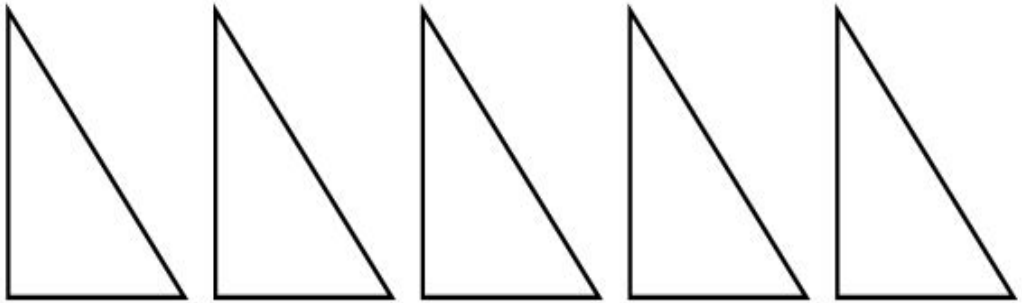