Maths

To develop understanding of halves and quarters of quantities

Miss Sidhu

Independent Task

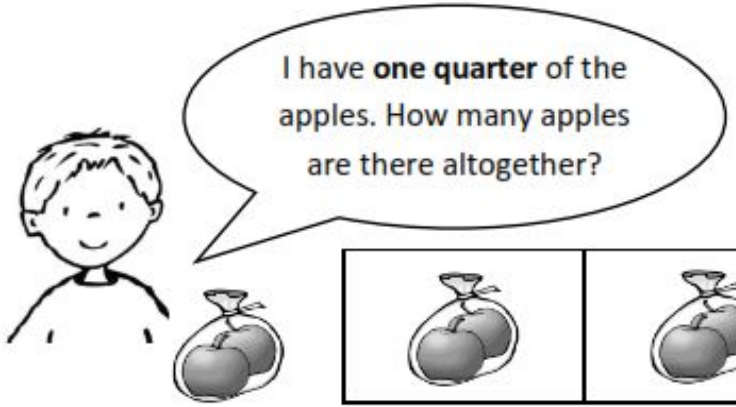

The whole is ___ apples.

One quarter of ____ is ____.

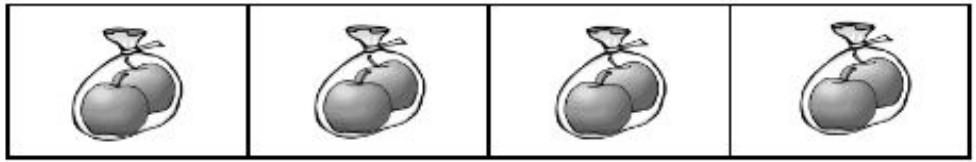

The whole is ___ apples.

One quarter of ____ is ____.

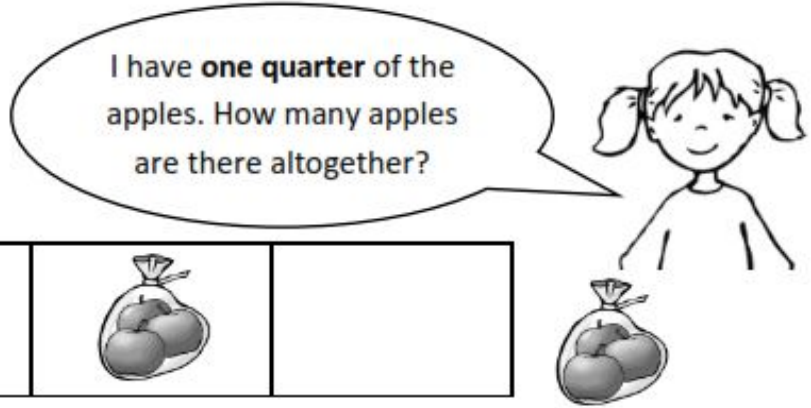

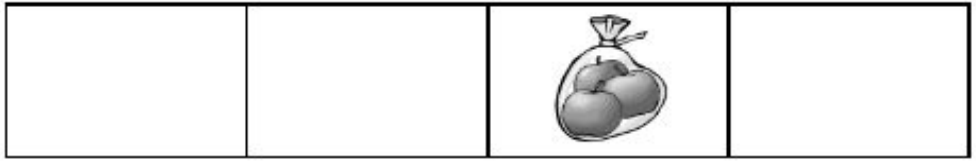

Challenge

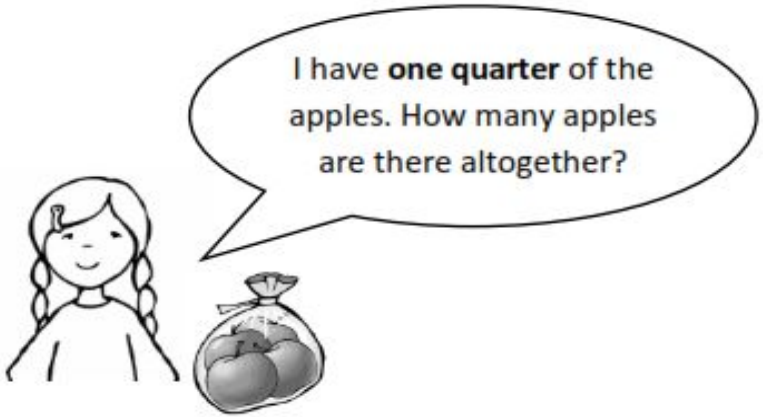

The whole is ___ apples.

One quarter of _____ is _____.

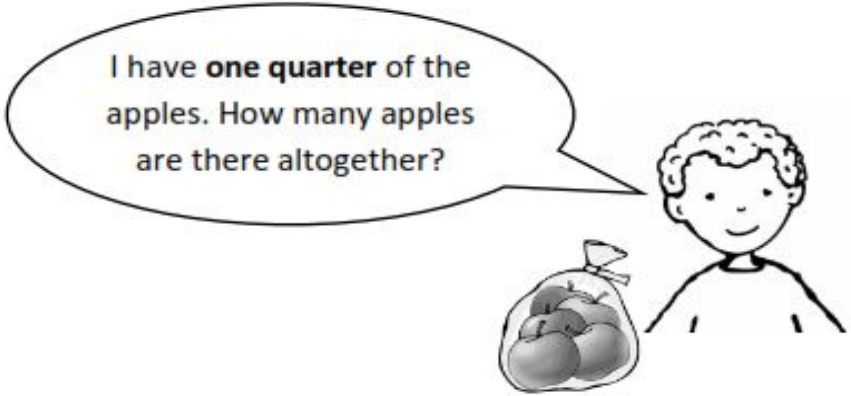

The whole is ___ apples.

One quarter of _____ is _____.

Answers

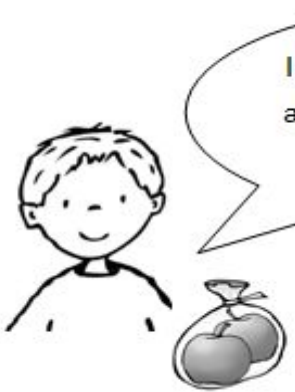

The whole is 8 apples.

One quarter of 8 is 2.

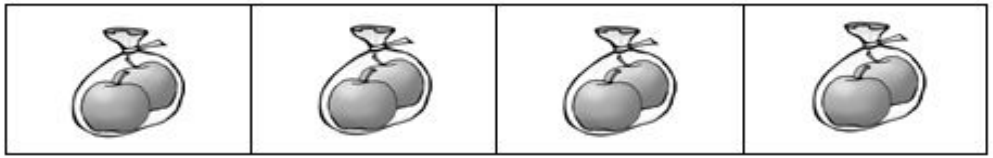

The whole is 12 apples.

One quarter of 12 is 3.

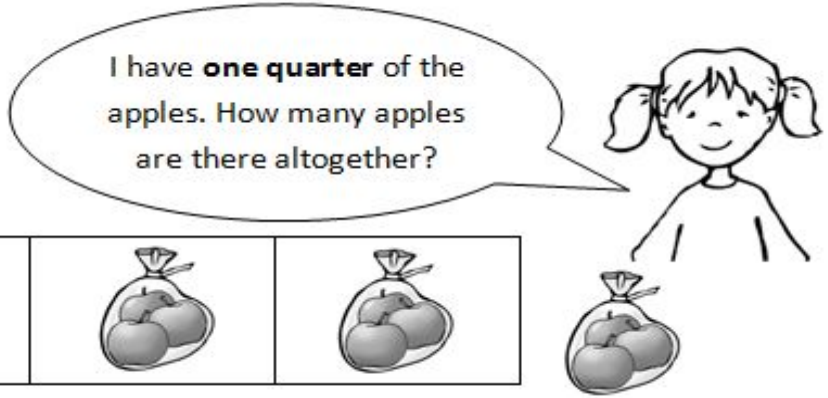

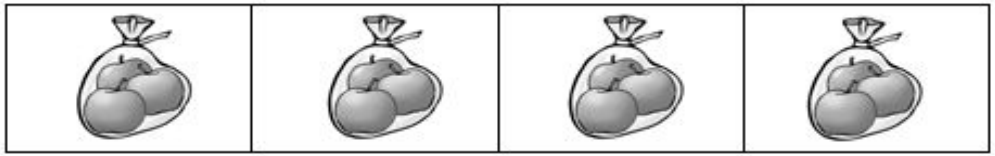

Challenge answers

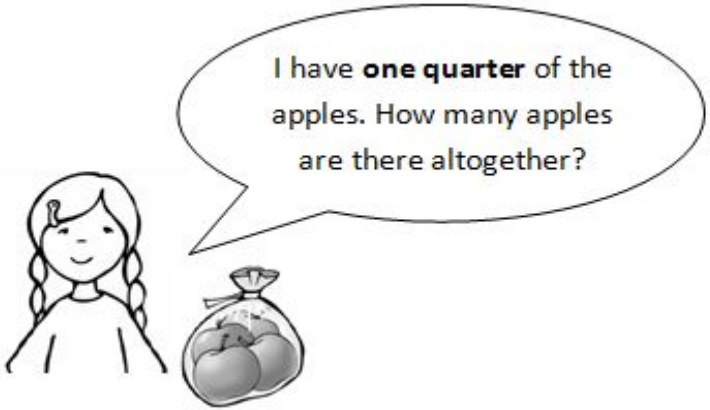

The whole is 16 apples.

One quarter of 16 is 4.

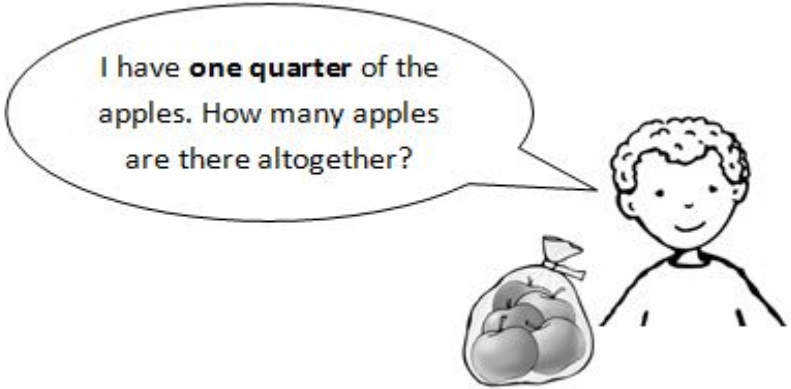

The whole is 20 apples.

One quarter of 20 is 5.